Cambridge International Examinations
Cambridge Ordinary Level

ECONOMICS **2281/13**

Paper 1 Multiple Choice **October/November 2018**

45 minutes

Additional Materials: Multiple Choice Answer Sheet
Soft clean eraser
Soft pencil (type B or HB is recommended)

READ THESE INSTRUCTIONS FIRST

Write in soft pencil.
Do not use staples, paper clips, glue or correction fluid.
Write your name, Centre number and candidate number on the Answer Sheet in the spaces provided unless this has been done for you.
DO **NOT** WRITE IN ANY BARCODES.

There are **thirty** questions on this paper. Answer **all** questions. For each question there are four possible answers **A**, **B**, **C** and **D**.
Choose the **one** you consider correct and record your choice in **soft pencil** on the separate Answer Sheet.

Read the instructions on the Answer Sheet very carefully.

Each correct answer will score one mark. A mark will not be deducted for a wrong answer.
Any rough working should be done in this booklet.

This document consists of **10** printed pages and **2** blank pages.

© UCLES 2018

https://xtremepape.rs/

1 Which example of a factor of production in the fishing industry is correct?

	factor	example
A	capital	charges on loan for fishing boat
B	enterprise	salaries of fish warehouse managers
C	labour	profits of fish shop owners
D	land	fish in the sea

2 Hospital services are provided by the government and paid for through taxation. People cannot always get the treatment they require because of long waiting lists.

Of what is this an example?

A external cost

B market system

C perfectly inelastic supply

D scarcity

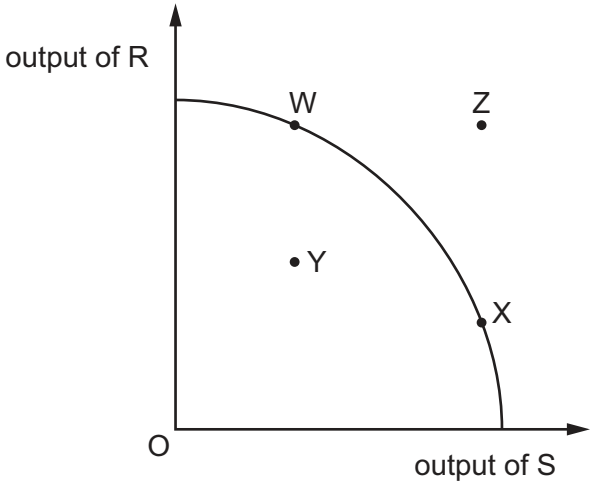

3 The diagram shows a production possibility curve (PPC) for an economy.

Which change on the diagram could represent an increase in unemployment?

A W to X **B** W to Y **C** Y to X **D** Y to Z

4 Who determines what goods and services are produced in a market economy?

A consumers

B employees

C government

D trade unions

https://xtremepape.rs/

5

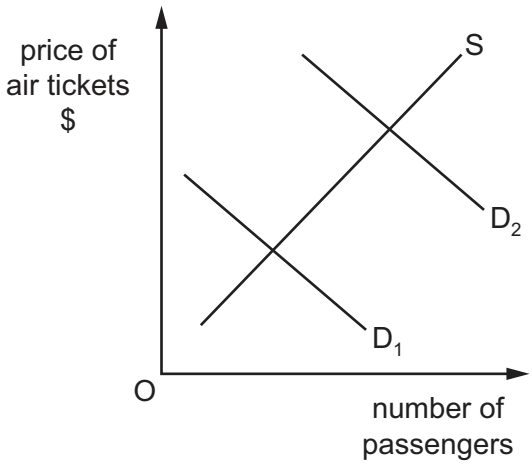

The diagram shows the demand for and the supply of air travel.

What could cause a shift of the demand curve from D_1 to D_2?

A an increase in airline costs

B an increase in airport taxes

C an increase in incomes

D an increase in worldwide terrorism

6 In 2015, the world price of oil fell rapidly due to changes in the conditions of demand and supply. One change was the use of a new method of extraction called fracking.

Which event would **not** have contributed to the fall in prices?

A China's growth slowed leading to lower oil imports.

B Saudi Arabia increased the volume of its oil supplies.

C UK protest groups prevented the introduction of fracking projects.

D USA became more self-sufficient in oil due to fracking and reduced imports.

7 The table shows the demand and supply for spices in a market in Africa.

price per kg (US$)	quantity demanded (kg)	quantity supplied (kg)
10	50	10
20	40	20
30	30	30
40	20	40

When the price rises from US$20 to US$30 per kg, what is the price elasticity of demand (PED) for spices?

A 0.25 **B** 0.5 **C** 1.0 **D** 2.0

https://xtremepape.rs/

8 What is a function of a country's stock exchange?

A to act as lender of last resort to commercial banks

B to provide a market for the purchase and sale of shares

C to provide short-term loans for investment

D to set interest rates within the country

9 What might cause an increase in the earnings of a doctor in a government health service?

A an increasing number of doctors graduate from university each year

B an increasing number of people need health care

C the government spends less on the nation's health services

D the population becomes more aware of healthy eating

10 What would put a trade union in a strong bargaining position to negotiate higher wages for its members in a particular firm?

A The demand for the product produced by the workers has an inelastic demand.

B The economy is experiencing high unemployment.

C The proportion of the firm's workers in the union is low.

D Wage costs are a high proportion of total costs for firms in the industry.

11 What is **most** likely to encourage the immediate purchase of an expensive item such as a new car?

A anticipating a fall in the rate of inflation

B expecting interest rates to fall

C making it easier to obtain a loan

D needing to plan for unexpected emergencies

12 The table shows characteristics of a market.

What are the characteristics of a perfectly competitive market?

	product	number of buyers	number of sellers	role of firm
A	identical	many	many	price taker
B	identical	one	many	price maker
C	similar	many	many	price taker
D	unique	few	few	price maker

https://xtremepape.rs/

13 A computer chip manufacturer expands by taking over a computer chip designer.

Of what is this an example?

A backward vertical integration

B diversifying integration

C forward vertical integration

D horizontal integration

14 The table shows a firm's average revenue and average cost at different levels of output.

When all output is sold, which level of output gives maximum profit?

	output (units)	average revenue (US$)	average cost (US$)
A	5	10	30
B	10	20	20
C	15	25	15
D	20	30	18

15 Which statement about total fixed cost is correct?

A It falls as output increases.

B It is calculated by adding total cost and total variable cost.

C It is calculated by dividing total cost by output.

D It must be paid even if output is zero.

16 What is **most** likely to be an example of a progressive tax?

A customs duties on imported goods

B excise duties on cigarettes

C income tax

D sales tax

17 When is a government said to balance its budget?

A when all goods and services are taxed equally

B when economic growth is the same in all regions of the economy

C when its total income equals its total expenditure

D when total exports equal total imports

https://xtremepape.rs/

18

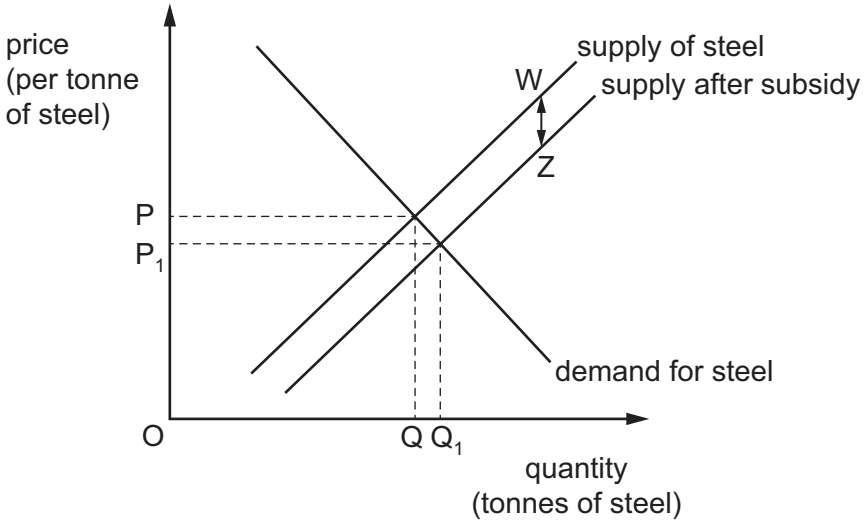

A government aims to boost production and increase sales of steel by subsidising private producers. A subsidy equal to W – Z per tonne is paid.

According to the diagram, what would be the value of sales of steel after the subsidy?

A OP × OQ **B** $OP_1 \times OQ_1$ **C** WZ × OQ **D** $WZ \times OQ_1$

19 In which case is success for the government in achieving the first aim likely to cause problems in achieving the second?

	first aim	second aim
A	full employment	price stability
B	high economic growth	full employment
C	price stability	stable balance of payments
D	stable balance of payments	more even distribution of income

20 When is a recession said to occur?

A Economic growth in the economy falls for at least two consecutive quarters.

B Gross domestic product (GDP) falls for at least two consecutive quarters.

C The current account of the balance of payment is in deficit for at least two consecutive quarters.

D The government experiences a budget deficit for at least two consecutive quarters.

https://xtremepape.rs/

21 Which country is suffering from the worst deflation?

	annual change in indicator		
	inflation %	unemployment rate %	real GDP per capita (US$) %
A	–5	+3	–3
B	–2	–2	–2
C	+2	–3	+1
D	+12	+10	+3

22

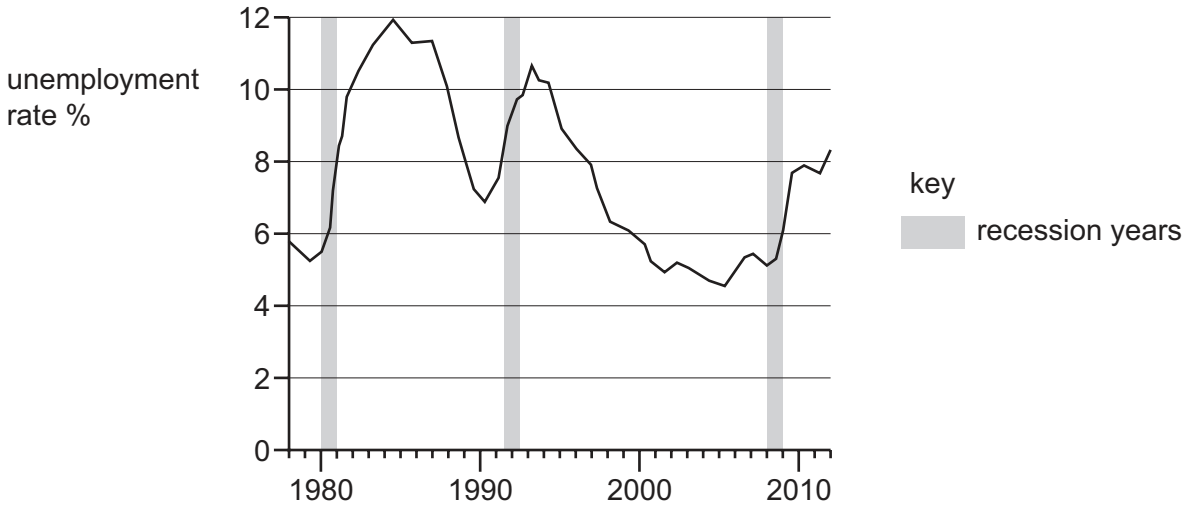

The diagram shows the rate of unemployment and the periods of recession in a country between 1978 and 2012.

What can be concluded from the diagram?

A Each recession lasted for more than two years.

B Recessions occurred at regular intervals.

C The unemployment rate peaked in a recession period.

D The unemployment rate rose during recession periods.

https://xtremepape.rs/

23 A country experienced its usual August increase in the rate of unemployment. Unfortunately this was followed by the loss of jobs resulting from the regular downturn in global economic activity.

Which types of unemployment occurred?

	first type of unemployment (August)	second type of unemployment (global downturn)
A	cyclical	structural
B	frictional	seasonal
C	seasonal	cyclical
D	structural	frictional

24 What is the **most** likely effect of raising the retirement age in a country?

A government spending increases

B net immigration increases

C spending on pensions increases

D working population increases

25 What describes absolute and relative poverty?

	absolute poverty	relative poverty
A	when there are low birth rates, high death rates, and high levels of migration	when there are high birth rates, low death rates, and low levels of migration
B	when a person does not have enough money for food, shelter, and clothes	when a person earns less than others in the same society
C	when everyone has an income below US$1.90 a day	when half the population has an income of US$1.90 a day
D	when necessities cannot be afforded	when luxuries cannot be afforded

26 Developing countries are sometimes given aid by charities and foreign governments.

Which aid programme would be **least** likely to lead to long-term economic growth?

A the building of an irrigation system

B the construction of a new airport

C the distribution of gifts of food

D the training of technical staff

https://xtremepape.rs/

27 A government imposes a limit of 2 million on the number of smartphones imported into the country.

Which term is given to this limitation?

A ban

B embargo

C quota

D tariff

28 What is **most** likely to happen if South Korea builds a factory in Switzerland that becomes profitable?

A South Korea's imports of goods will decrease.

B South Korea's investment income will increase.

C Switzerland's trade balance in goods will worsen.

D Switzerland's trade balance in services will improve.

29 In July 2015, Australia's balance of trade with the rest of the world was –2809 billion Australian dollars. In January 2016 it was –3294 billion Australian dollars.

What describes Australia's balance of trade over this period?

	balance of trade	trend
A	deficit	improving
B	deficit	worsening
C	surplus	improving
D	surplus	worsening

https://xtremepape.rs/

30 The table shows the tariffs imposed on imported tropical fruit in the European Union (EU) according to the degree of processing.

	EU tariffs (% rate)
fresh tropical fruit	8.0
canned tropical fruit	11.3
bottled tropical fruit drinks	23.6

What might be the reason for this pattern of tariffs?

A to encourage imports of processed products into the EU

B to encourage tropical countries' exports

C to help manufacturing industries in the EU

D to help tropical countries develop manufacturing industries

https://xtremepape.rs/

BLANK PAGE

https://xtremepape.rs/

BLANK PAGE

Permission to reproduce items where third-party owned material protected by copyright is included has been sought and cleared where possible. Every reasonable effort has been made by the publisher (UCLES) to trace copyright holders, but if any items requiring clearance have unwittingly been included, the publisher will be pleased to make amends at the earliest possible opportunity.

To avoid the issue of disclosure of answer-related information to candidates, all copyright acknowledgements are reproduced online in the Cambridge International Examinations Copyright Acknowledgements Booklet. This is produced for each series of examinations and is freely available to download at www.cie.org.uk after the live examination series.

Cambridge International Examinations is part of the Cambridge Assessment Group. Cambridge Assessment is the brand name of University of Cambridge Local Examinations Syndicate (UCLES), which is itself a department of the University of Cambridge.

© UCLES 2018

https://xtremepape.rs/